Name: ..... Date: ____ / ____ / _____

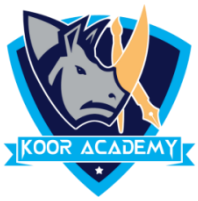

Count the objects and choose the suitable number

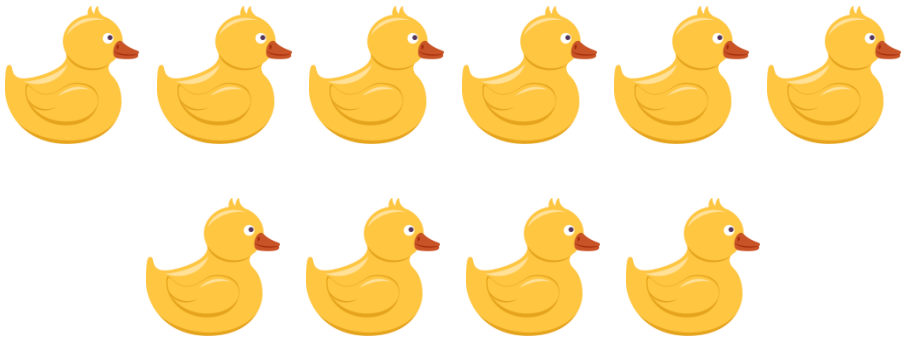

A) 10 B) 20 C) 30

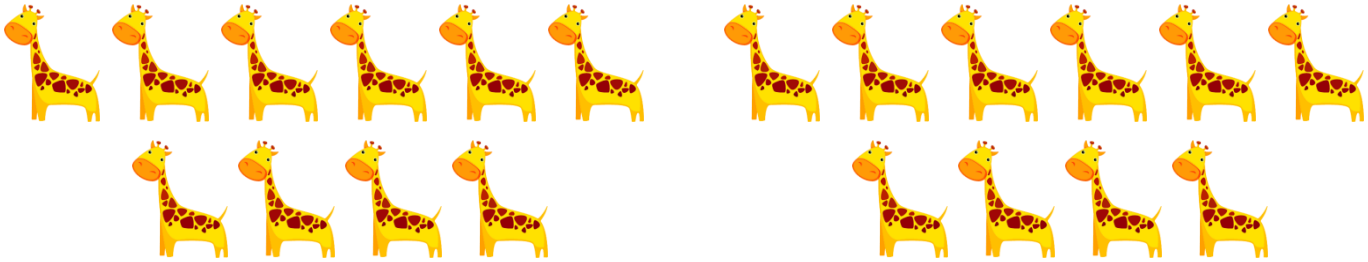

A) 30 B) 20 C) 10

Name: ..... Date: ____ / ____ / _____

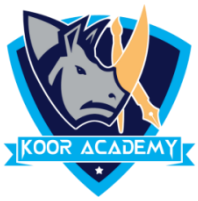

Count the objects and choose the suitable number

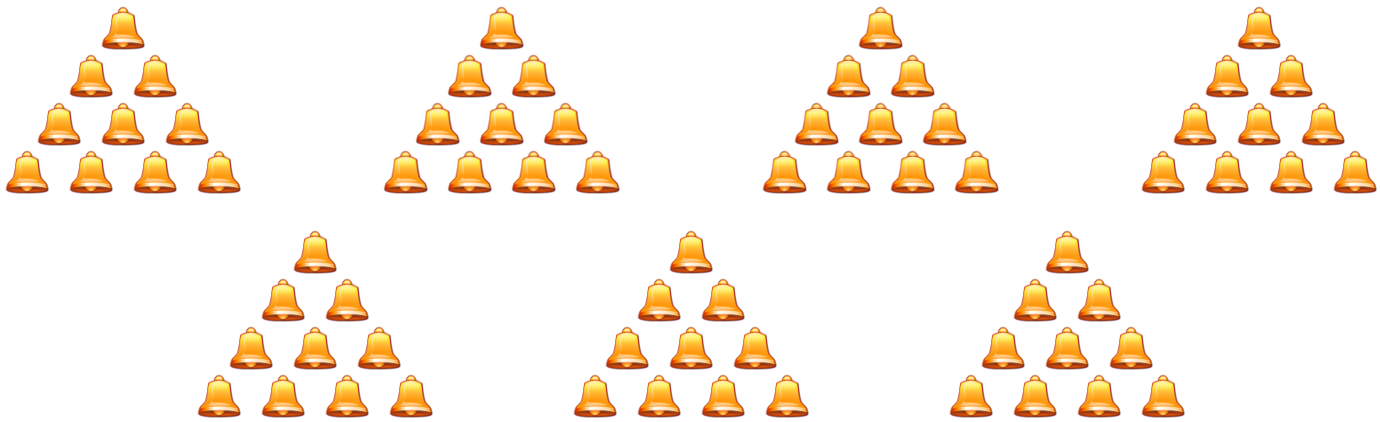

A) 80 B) 70 C) 65

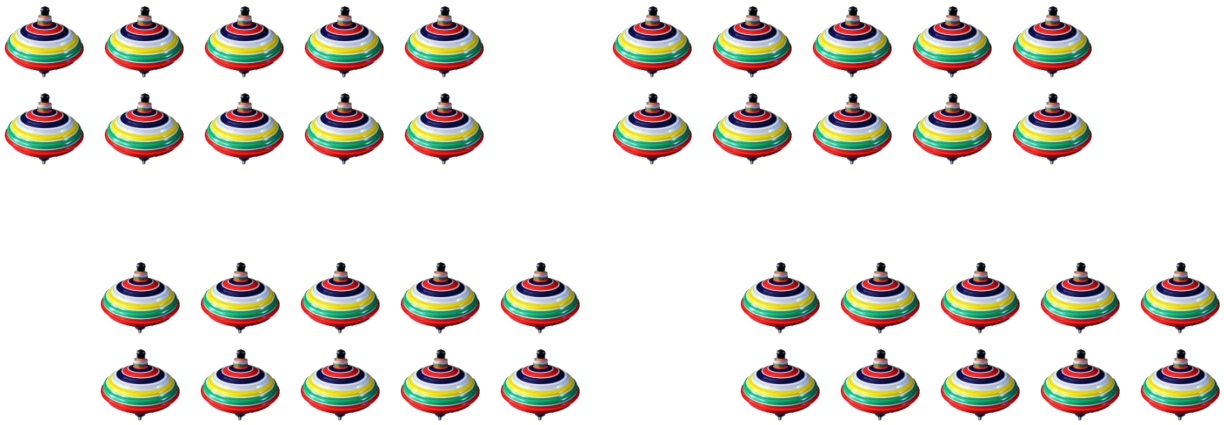

A) 40 B) 50 C) 80

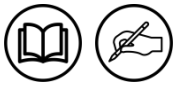

Name: ..... Date: ____ / ____ / _____

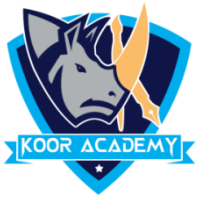

Count the objects and choose the suitable number

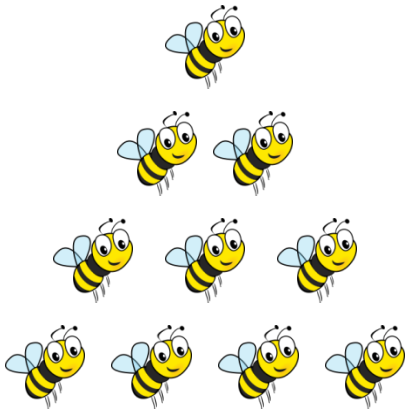

A) 30

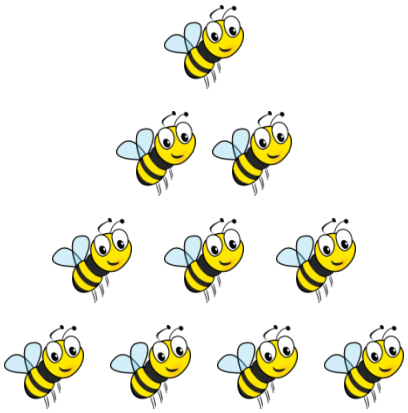

B) 20

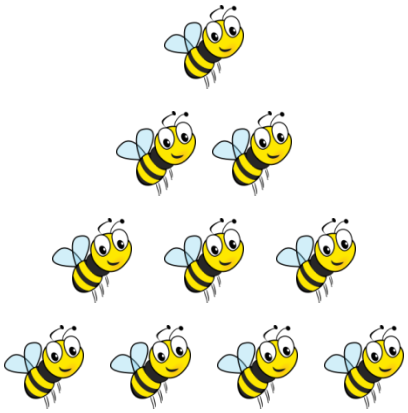

C) 40

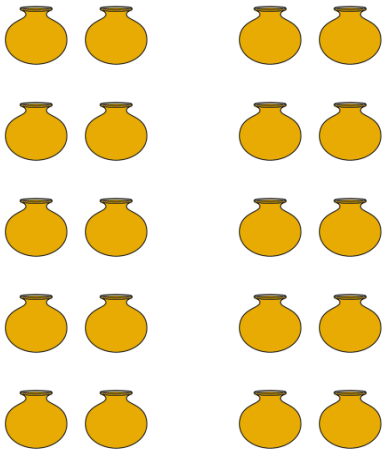

A) 60

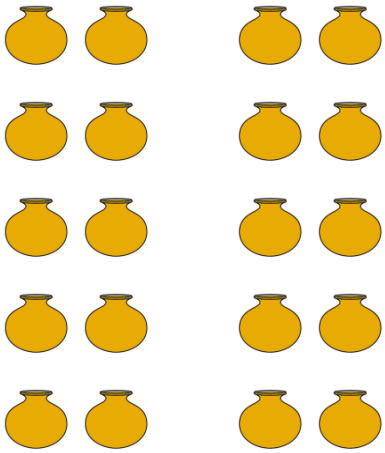

B) 70

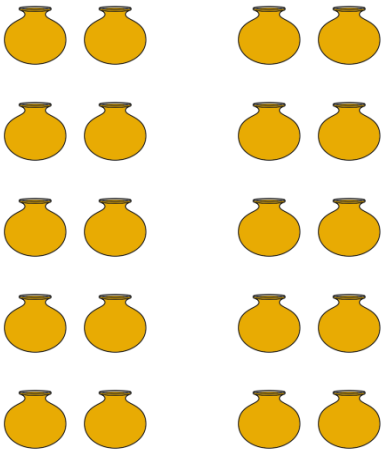

C) 80